Name _____

Enrichment
**5-8**

# How Many Is That?

Add the numbers shown.
Circle the 2 numbers you add first.

**1.**

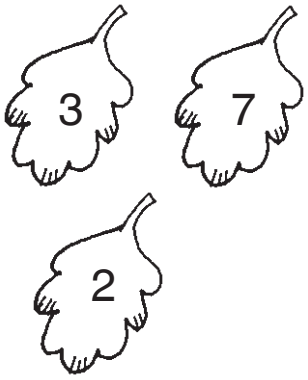

3
7
+ 2
12

**2.**

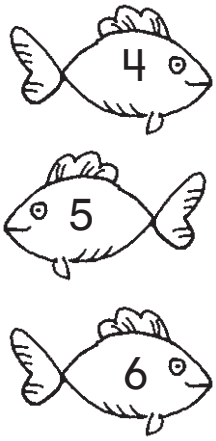

_____
_____
+ _____

**3.**

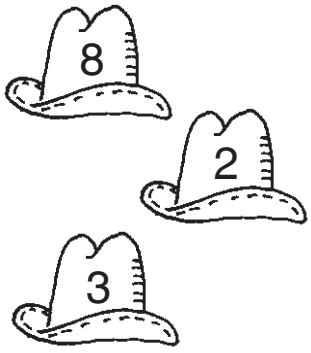

_____
_____
+ _____

**4.**

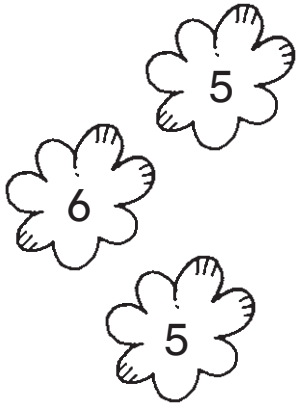

_____
_____
+ _____

**5.**

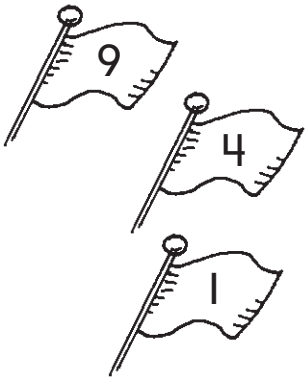

_____
_____
+ _____

**6.**

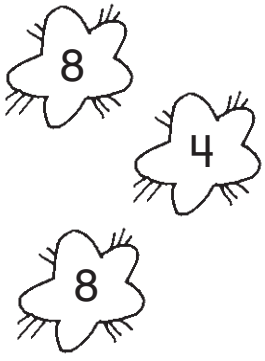

_____
_____
+ _____

Copyright © Pearson Education, Inc., or its affiliates. All Rights Reserved. 